Money

Help Kieran and his family buy travel essentials for their holidays at the airport. Add the items together and see how they need to pay.

Item		Price
sleeping pillow	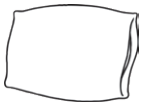	8c
sunglasses	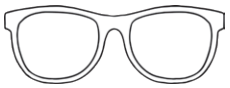	4c
water bottle	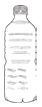	2c
luggage padlock	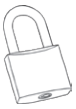	6c
headphones	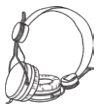	3c
towel	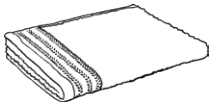	5c

Work out the total cost of these items.

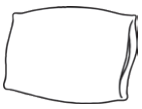 + 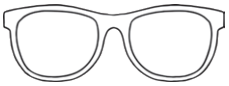 = _____

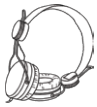 + 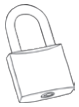 = _____

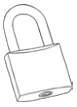 + 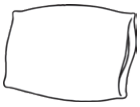 = _____

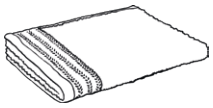 + 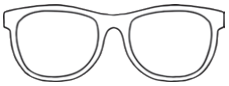 = _____

visit twinkl.com

Money

Help Kieran and Niamh to buy travel essentials for their holiday.
Add the items together and see how much they need to pay.

Item		Price
camera	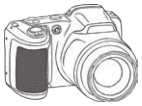	7c
sun cream	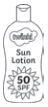	8c
binoculars	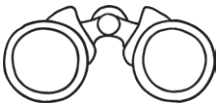	6c
rubber ring	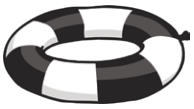	7c
headphones	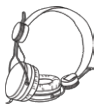	4c
toothpaste	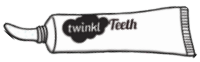	5c

Work out the total cost of these items.

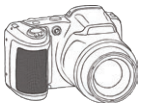 + 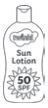 = _____

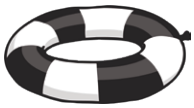 + 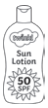 = _____

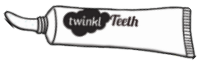 + 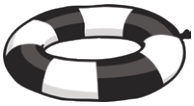 = _____

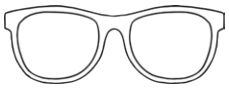 + 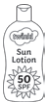 = _____

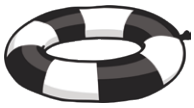 + 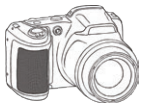 = _____

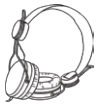 + 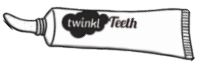 = _____

visit twinkl.com

Money **Answers**

Help Kieran and his family buy travel essentials for their holidays at the airport. Add the items together and see how much they need to pay.

Item		Price
sleeping pillow	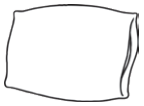	8c
sunglasses	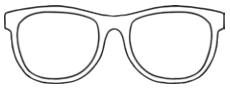	4c
water bottle	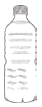	2c
luggage padlock	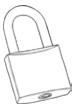	6c
headphones	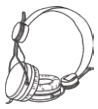	3c
towel	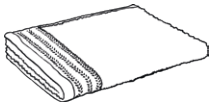	5c

Work out the total cost of these items.

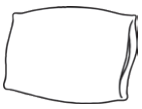 + 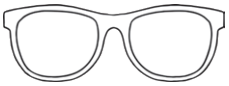 = 12c

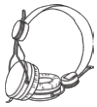 + 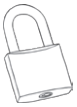 = 9c

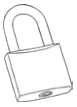 + 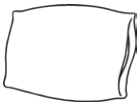 = 14c

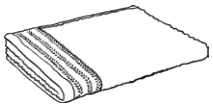 + 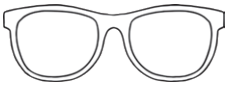 = 9c

visit twinkl.com

Money **Answers**

Help Kieran and Niamh to buy travel essentials for their holiday.
Add the items together and see how much they need to pay.

Item		Price
camera	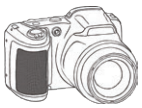	7c
sun cream	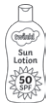	8c
binoculars	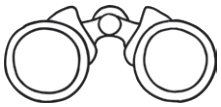	6c
rubber ring	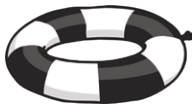	7c
headphones	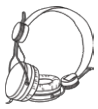	4c
toothpaste	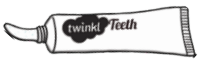	5c

Work out the total cost of these items.

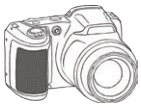 + 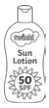 = 15c

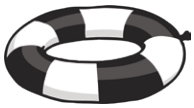 + 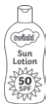 = 15c

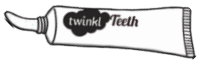 + 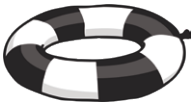 = 12c

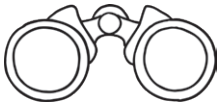 + 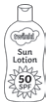 = 14c

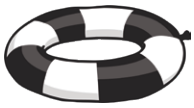 + 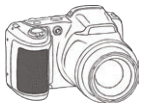 = 14c

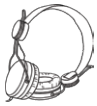 + 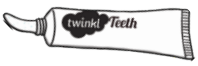 = 9c

visit twinkl.com