Number Zero Formation

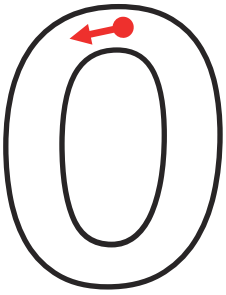

Trace over these numbers and then try writing your own.

0 0 0 0 0 0 0 0 0 0

Write the answers in the circles.

What is one less than 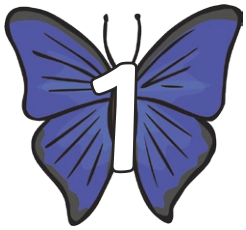

What is two less than 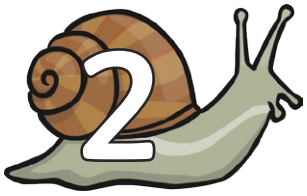

What is three less than 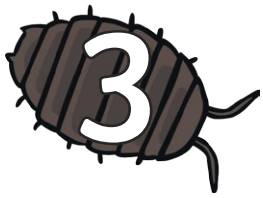

Number One Formation

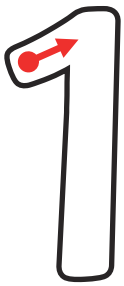

Trace over these numbers and then try writing your own.

1 1 1 1 1 1 1 1 1 1 1

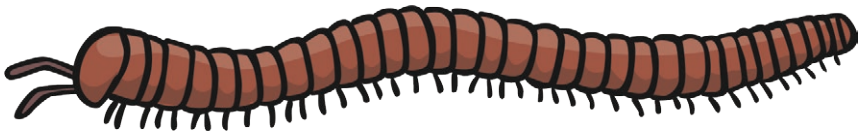

How many minibeasts can you count? Write the answer in the circle.

millipede

Number Two Formation

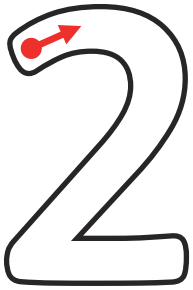

Trace over these numbers and then try writing your own.

2 2 2 2 2 2 2 2 2 2 2

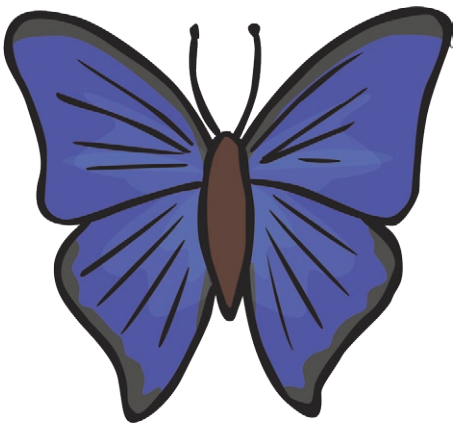

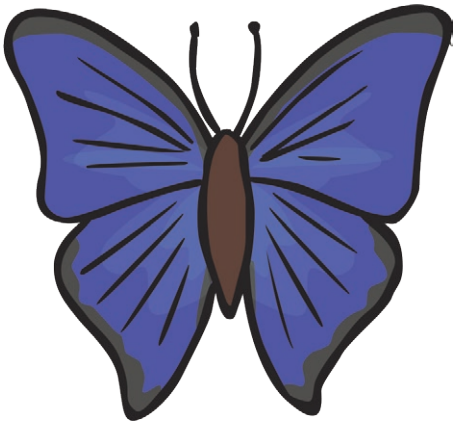

How many minibeasts can you count? Write the answer in the circle.

butterflies

Number Three Formation

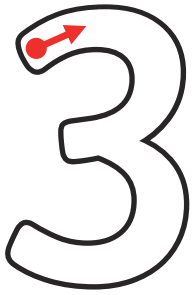

Trace over these numbers and then try writing your own.

3 3 3 3 3 3 3 3 3 3

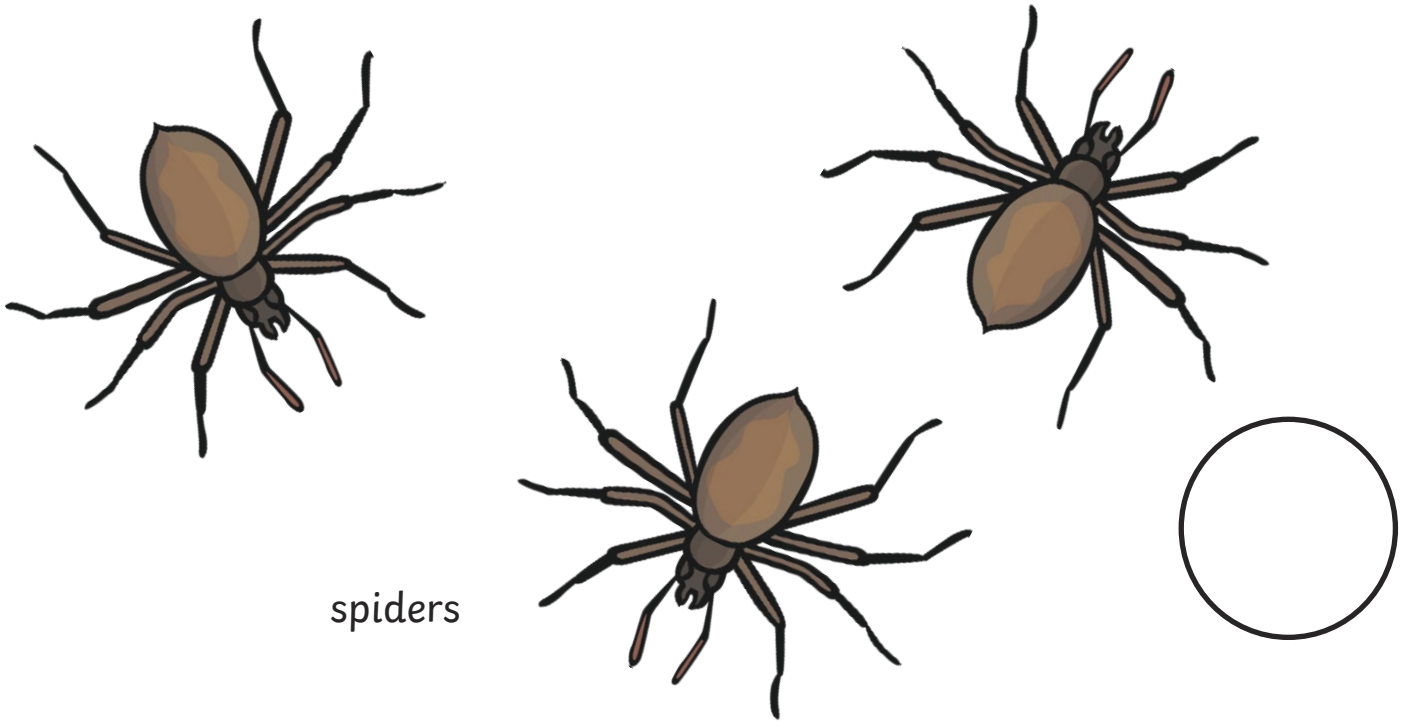

How many minibeasts can you count? Write the answer in the circle.

spiders

Number Four Formation

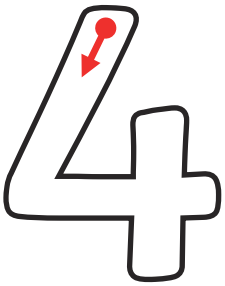

Trace over these numbers and then try writing your own.

4 4 4 4 4 4 4 4 4 4

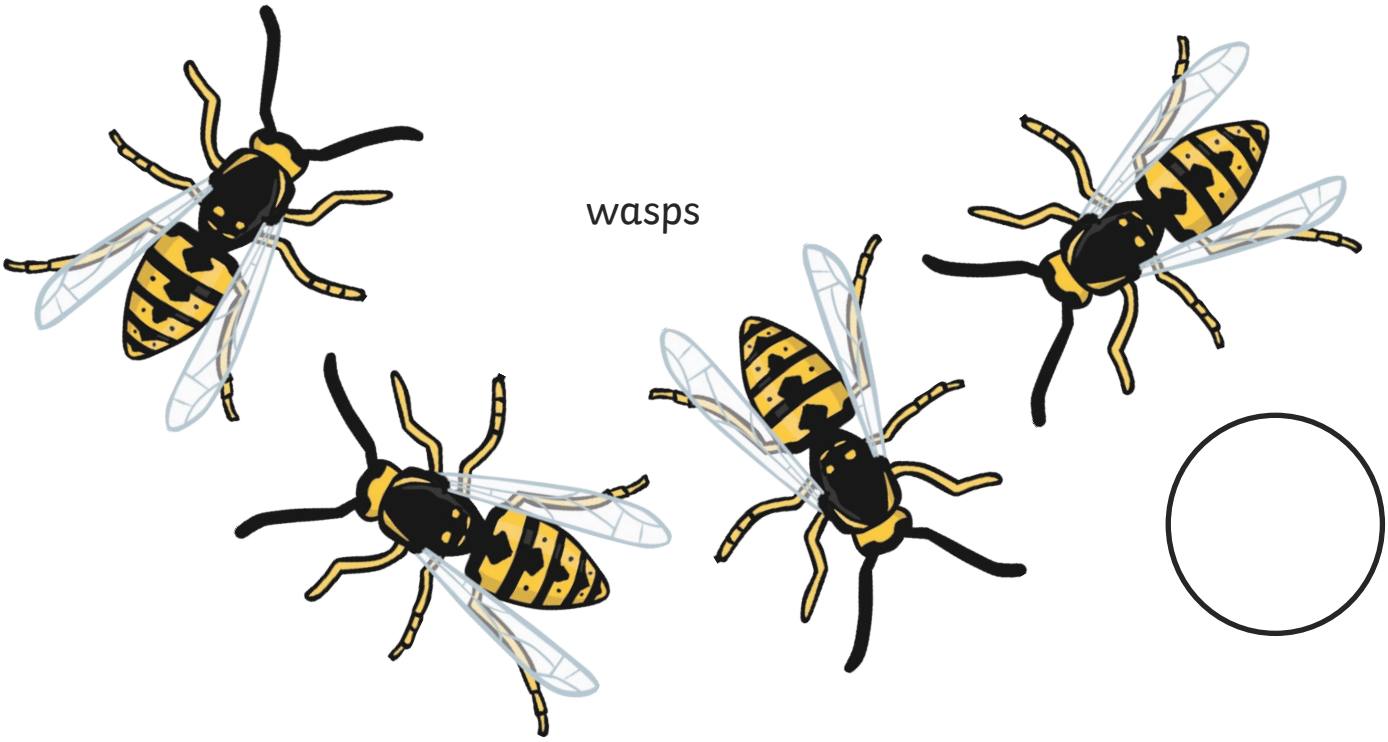

How many minibeasts can you count? Write the answer in the circle.

Number Five Formation

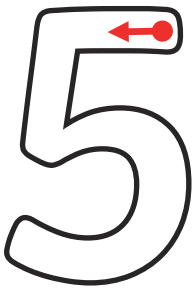

Trace over these numbers and then try writing your own.

5 5 5 5 5 5 5 5 5 5 5

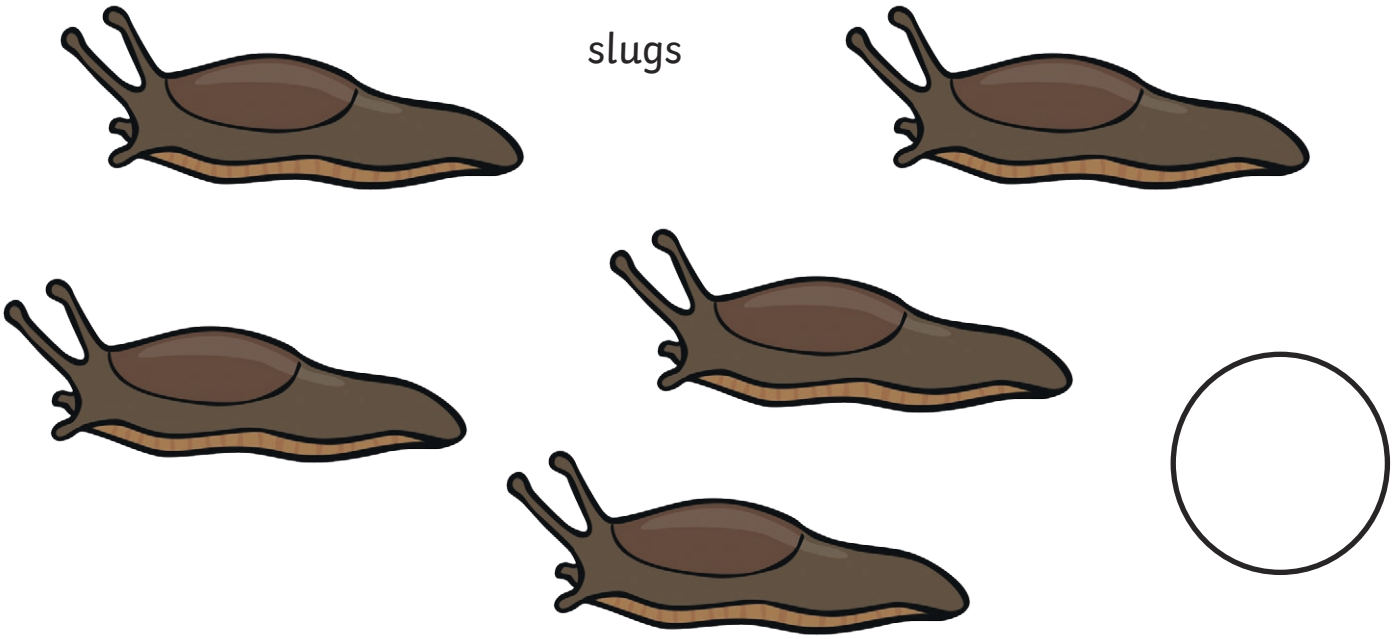

How many minibeasts can you count? Write the answer in the circle.

Number Six Formation

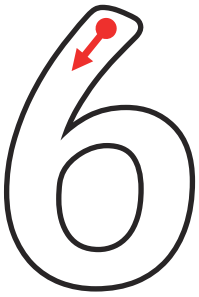

Trace over these numbers and then try writing your own.

6 6 6 6 6 6 6 6 6 6 6

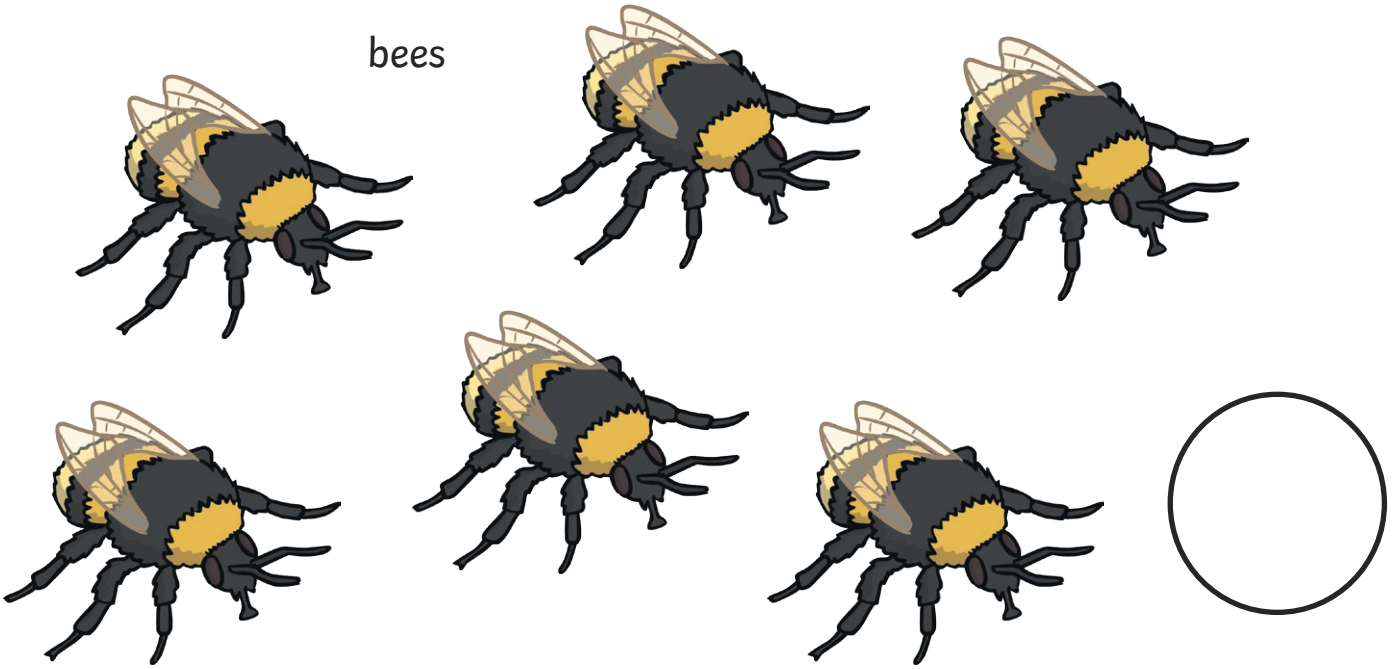

How many minibeasts can you count? Write the answer in the circle.

bees

Number Seven Formation

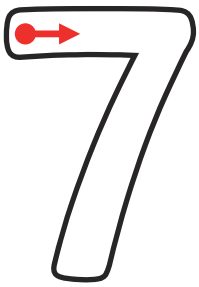

Trace over these numbers and then try writing your own.

7 7 7 7 7 7 7 7 7 7 7

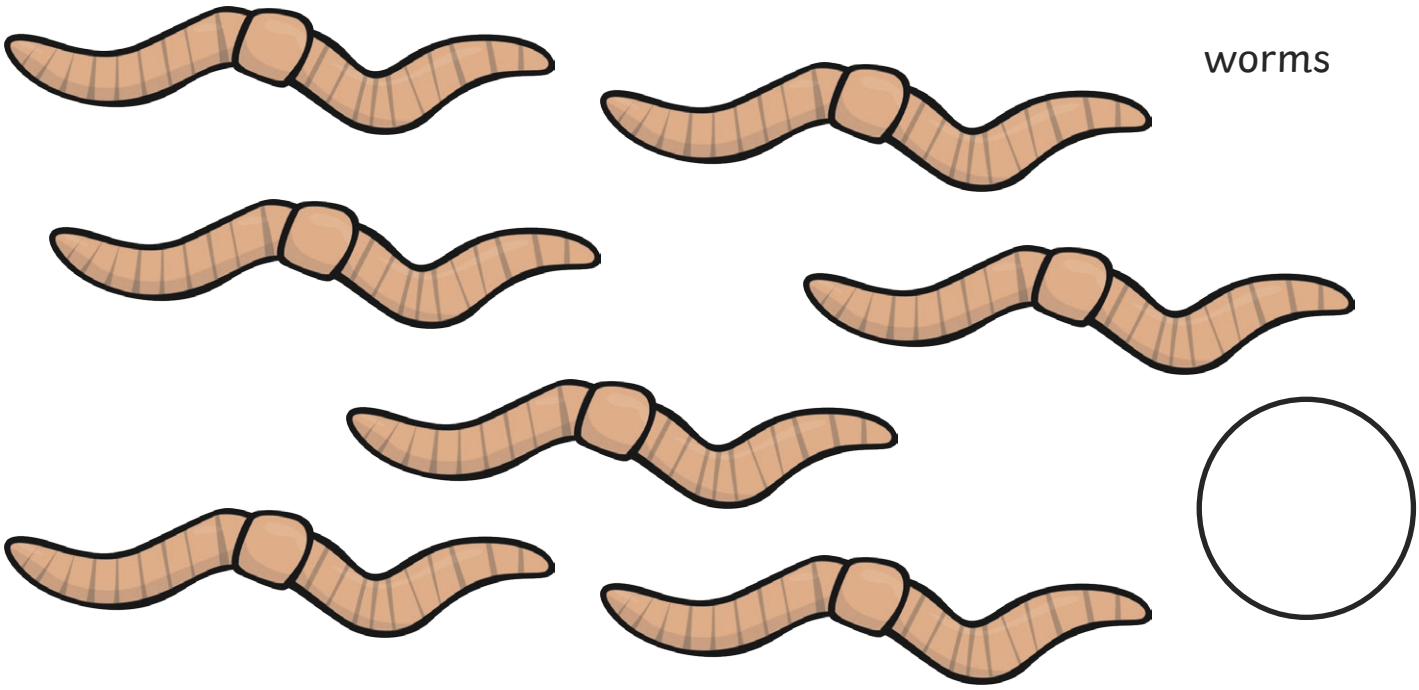

How many minibeasts can you count? Write the answer in the circle.

worms

Number Eight Formation

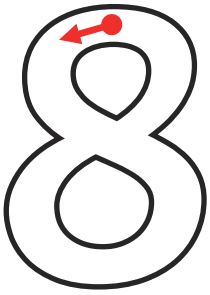

Trace over these numbers and then try writing your own.

8 8 8 8 8 8 8 8 8 8

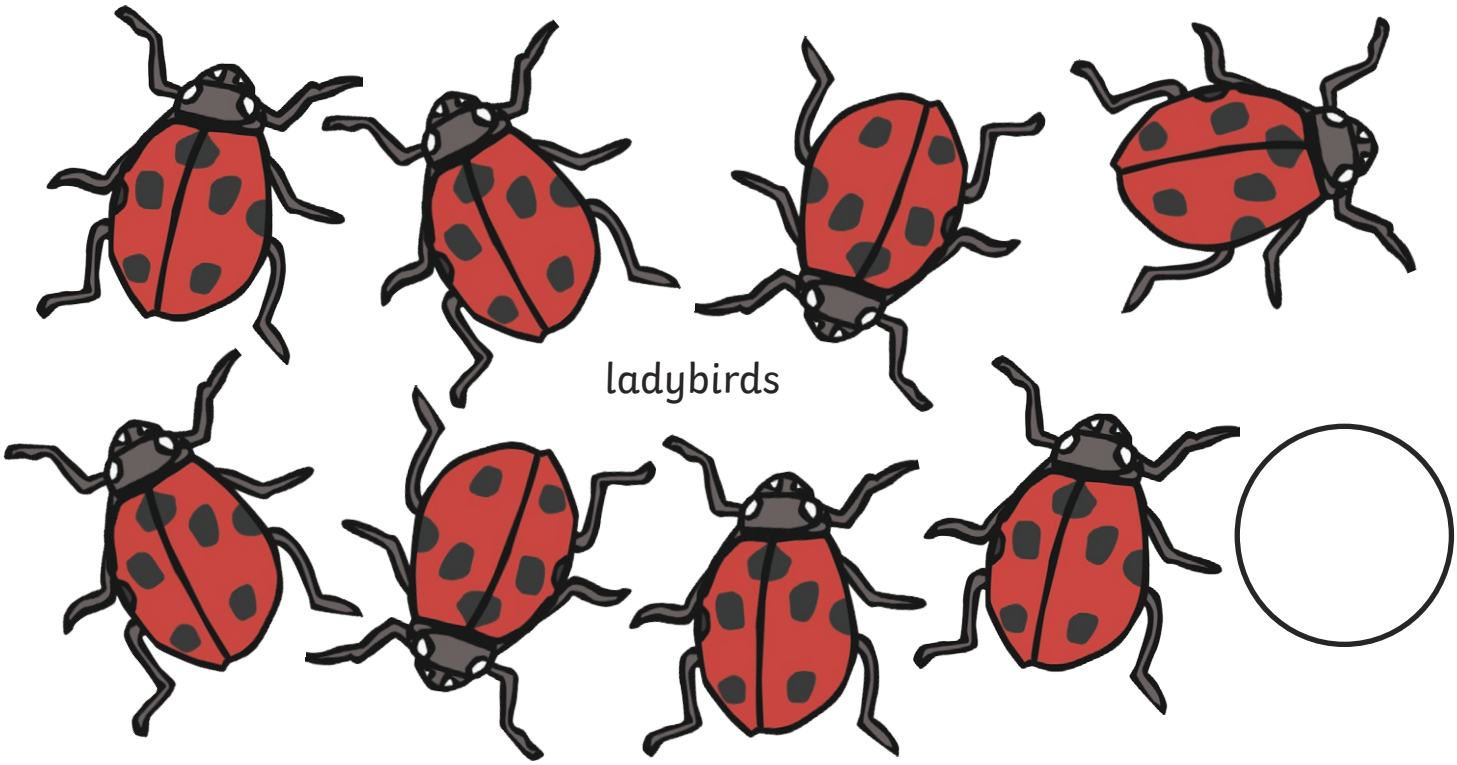

How many minibeasts can you count? Write the answer in the circle.

Number Nine Formation

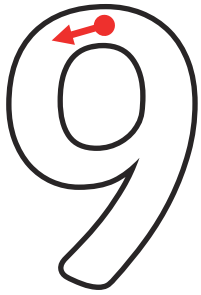

Trace over these numbers and then try writing your own.

9 9 9 9 9 9 9 9 9 9

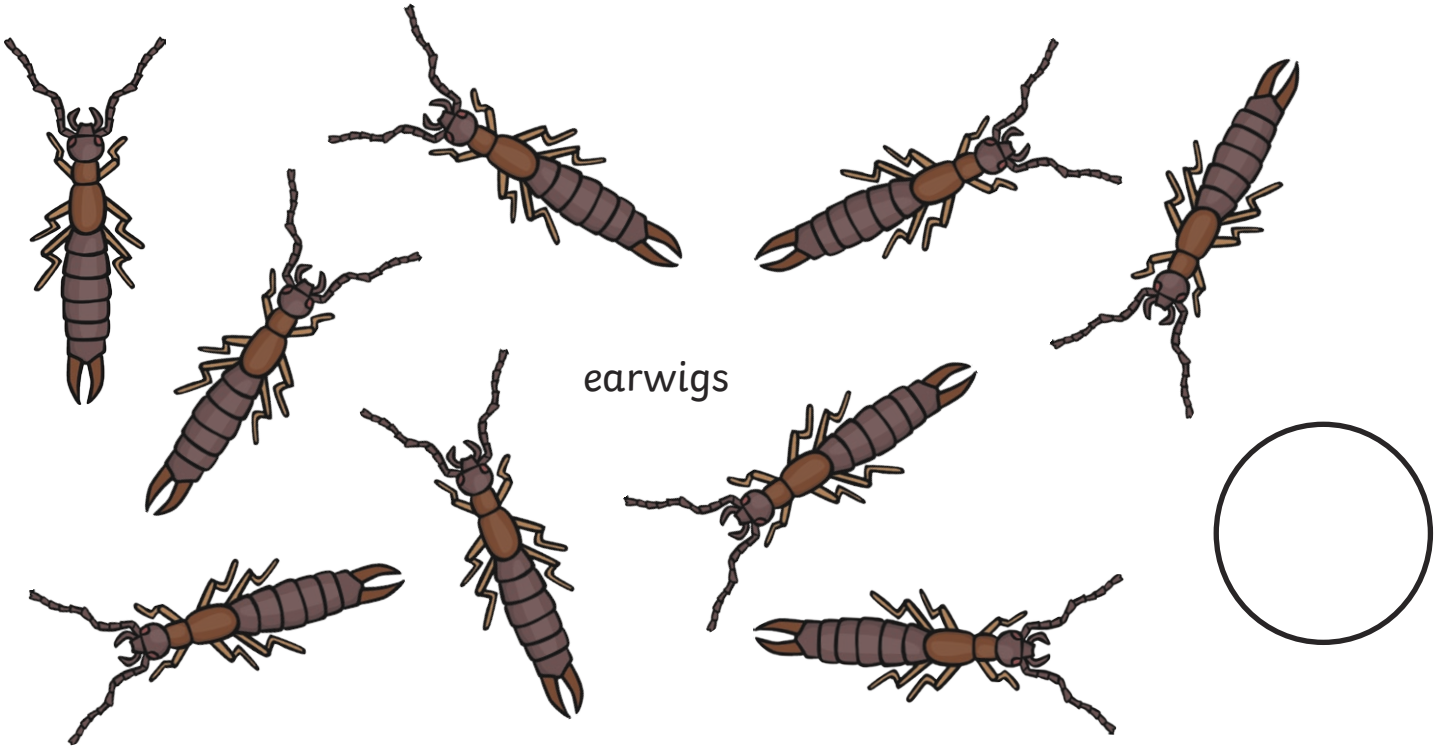

How many minibeasts can you count? Write the answer in the circle.